LU 8.2 Is your polygon same as mine?

Introduction

Have you ever wondered how would you describe a triangle that is in your mind to somebody on a phone? What do you really tell, do you tell sides or angles? And is it possible, that the person would get the exact same figure that you had in mind? Moreover, how can you do that by giving minimum information? Today we will try to answer these questions by investigating some examples, making observations, and verifying or refuting these observations.

Task 1: Drawing your triangle

Draw a triangle of your choice on the given blank sheet of paper. Measure the sides and the angles of the triangle and name the triangle.

Now see triangles drawn by your friends. Do you see anything interesting? What is it?

_____

_____

Keep the paper safe, on which you drew your triangle, we will be coming back to this triangle later in the activity.

Task 2A: Constructing a triangle when one side is given

You know that only one side of the triangle is 6 cm. Now using this information draw a triangle on the given paper. Name your triangle.

Now study the triangle drawn by your partner.

Is your triangle same as your partner's?

_____

How did you compare these two triangles?

_____

You and your partner both were given one angle of 55°. Did you both get exactly the same triangles? Why?

_____

Task 2B: Constructing a triangle when one angle is given

You know that only one angle of the triangle is 55°. Now using this information draw a triangle on the given paper. Name your triangle.

Now study the triangle drawn by your partner.
Is your triangle same as your partner's?

_____

How did you compare these two triangles?

_____

You and your partner both were given one angle of 55°. Did you both get exactly the same triangles? Why?

_____

_____

Task 3: Construct a triangle when two measures are given

Group A: Draw a triangle whose sides are 5 cm and 3 cm. Name your triangle.

Group B: Draw a triangle whose one side is 6 cm and one angle is 55^0. Name your triangle.

Group C: Draw a triangle whose two angles are 50^0 and 75^0. Name your triangle.
Now study the triangle drawn by your partner.

Is your triangle same as your partner's?

_____

How did you compare these two triangles?

_____

_____

Group A:
You and your partner, both were given two sides, 5 cm, and 3 cm.
Did you both get exactly the same triangles? Why?

Group B:
You and your partner, both were given one side, 6 cm and one angle 55^0.
Did you both get exactly the same triangles? Why?
Group C:

You and your partner, both were given two angles, 50^0 and 75^0.
Did you both get exactly the same triangles? Why?

_____

_____

Task 4: Construct a triangle when three measures are given

Group A1: Draw a triangle XYZ such that XY = 4 cm, YZ = 6 cm and XZ = 7 cm

Group A2: Draw a triangle ABC such that, AB = 5 cm, BC = 6 cm and $\angle ACB = 45^0$

Group B1: Draw a triangle IJK such that $\angle IJK = 40^O$, $\angle JKI = 65^O$ and $\angle JIK = 75^O$

Group B2: Draw a triangle STU such that $\angle UST = 50^o$, ST = 3 cm and $\angle STU = 65^o$

Group C1: Draw a triangle EFG such that EF = 7 cm, FG = 9 cm and $\angle GEF = 90^o$

Group C2: Draw a triangle PQR such that PQ = 5 cm, $\angle PQR = 50^o$ and QR = 4 cm

Now study the triangle drawn by your partner.

Is your triangle same as your partner's?

_____

How did you compare these two triangles?

_____

_____

_____

Task 5: Minimum conditions for the construction of a unique triangle

If you want your friend/partner to construct exactly the same triangle like the one you drew in Task 1, what minimum information you will have to provide such that she/he will also construct the exact same triangle?

_____

_____

If you think there are more than one ways to provide information such that a triangle, same as the one you drew in Task 1 could be constructed, please mention all those here.

_____

_____

Task 6: Constructing a quadrilateral

Now that you all know how to make a congruent triangle, let us figure out how to make a congruent quadrilateral. So if the minimum conditions for making a congruent triangle are three, what should be enough for a quadrilateral?

_____

Now given that all the sides of a quadrilateral are 3 cm, think about all the different quadrilaterals that you can draw. Make the constructions on the given blank sheet.

Did you or your partner get different quadrilaterals?

_____

So if only sides are given, is it always possible to get different quadrilaterals? How do you know?

_____

Imagine that you have to write to your friend about a quadrilateral. Now think of minimum information that you can send him/her, such that he/she gets the exact same quadrilateral as the one you had in your mind. What information you will send?

_____

_____

Think about why that set of information will lead to congruent or non-congruent quadrilaterals.

_____

_____

List the conditions that worked for constructing a unique quadrilateral.

_____

_____

Task 7:

We have found out the minimum information needed to draw congruent triangles and congruent quadrilaterals but let us look at some special triangles and quadrilaterals and find out what kind of minimum information we need to construct them.

1. How many conditions do you need to construct congruent equilateral triangles?

_____

2. How many pieces of information do you need to construct congruent squares?

_____

3. How many pieces of information do you need to construct congruent rectangles?

_____

4. How many pieces of information do you need to construct congruent rectangles?

_____

5. How many pieces of information do you need to construct congruent parallelograms?

_____

6. How many pieces of information do you need to construct congruent trapeziums?

_____

Task 8: Constructing a pentagon

Now that you all know how to make a congruent triangle or a congruent quadrilateral, let us figure out how to make a congruent pentagon. So if the minimum conditions for making a congruent triangle are three, and that for a quadrilateral are 5, what do you think the number of minimum conditions needed to construct a unique pentagon is?

_____

_____

Imagine that you have to write to your friend about a pentagon. Now think of minimum information that you can send him/her, such that he/she gets the exact same pentagon as the one you had in your mind. What information you will send?

_____

_____

Like in case of quadrilaterals for pentagons also there will be diagonals so 5 sides, 5 angles, and 5 diagonals, a total of 15 measures form the maximum information. Give students enough time to come up with combinations of information. Collect students' conjectures and lead the discussion for how it would work or not work.

Think about why that set of information will lead to congruent or non-congruent pentagons.

_____

_____

List the conditions that worked for making a unique pentagon.

_____

_____

Task 9:

Now that you know the minimum conditions needed for making a congruent triangle and a congruent quadrilateral, let us explore how many conditions are needed for constructing a congruent hexagon, or a congruent heptagon.

Make some guesses, and make constructions on the given sheets of paper, record your guesses in the given table below.

Number of sides in the polygon	**Name of the polygon**	**Minimum conditions required for constructing a congruent polygon**
3	Triangle	3
4	Quadrilateral	5
5	Pentagon	_____
6	Hexagon	_____
7	Heptagon	_____
8	Octagon	_____

Table 1

Proving our understanding

Let us find out how can we prove which guesses are right and which ones are wrong.

Draw a quadrilateral.

Draw the first triangle inside the quadrilateral.

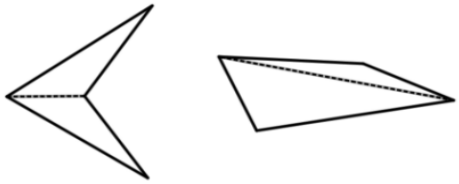

Figure 1

See Figure 1 here. (Here we have drawn two different types of quadrilaterals)

How many such triangles can be made inside each of these quadrilaterals?

_____

_____

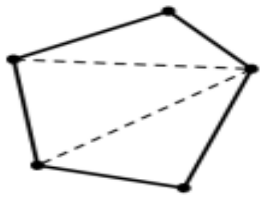

Figure 4

Yes, 2 such triangles can be made. We know that for constructing a congruent triangle we need 3 minimum conditions.

So in this case, to construct the first triangle we needed three minimum conditions. For the next triangle, we need three more, but as one side overlaps, you need only two conditions to construct triangle congruent to the second triangle. This also reconfirms with our understanding of minimum conditions needed for constructing a congruent quadrilateral.

What will happen if we do the same for a pentagon?

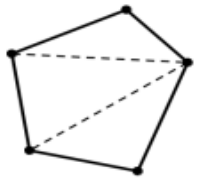

Figure 2

Let us draw a pentagon and see how many triangles can be made Inside a pentagon.

For the first triangle we need three conditions, for the second triangle we will need another 3 but then one side overlaps so we need only two. Similarly, for the third triangle, we need two more conditions.

So you can see that whenever you add a triangle, you add two conditions. So the minimum conditions necessary for constructing a congruent pentagon, are 7 (3 + 2 + 2). But these five conditions give us a unique pentagon, hence the minimum pieces of information needed to construct a unique pentagon is 7.

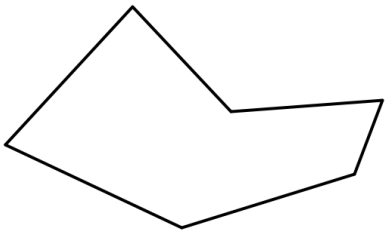

Figure 3

Let us try to figure this out for hexagons, heptagons, and octagons.

How many triangles in a hexagon? _____

What is the minimum number of conditions needed to construct unique hexagons? _____

Why?

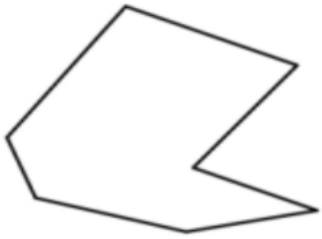

Figure 4

How many triangles in a heptagon? _____

What is the minimum number of conditions needed to construct unique heptagon? _____

Why? _____

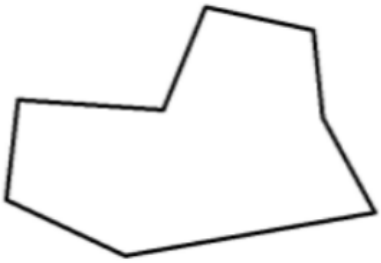

Figure 5

How many triangles in an octagon? _____

What is the minimum number of conditions needed to construct congruent octagon? _____

Why? _____

References:

http://www.amesa.org.za/amesal_n21_a12.pdf
https://www.mathopenref.com/congruentpolygons.html
NCERT textbook Class 7 Chapter 7
NCERT textbook Class 8 Chapter 4